


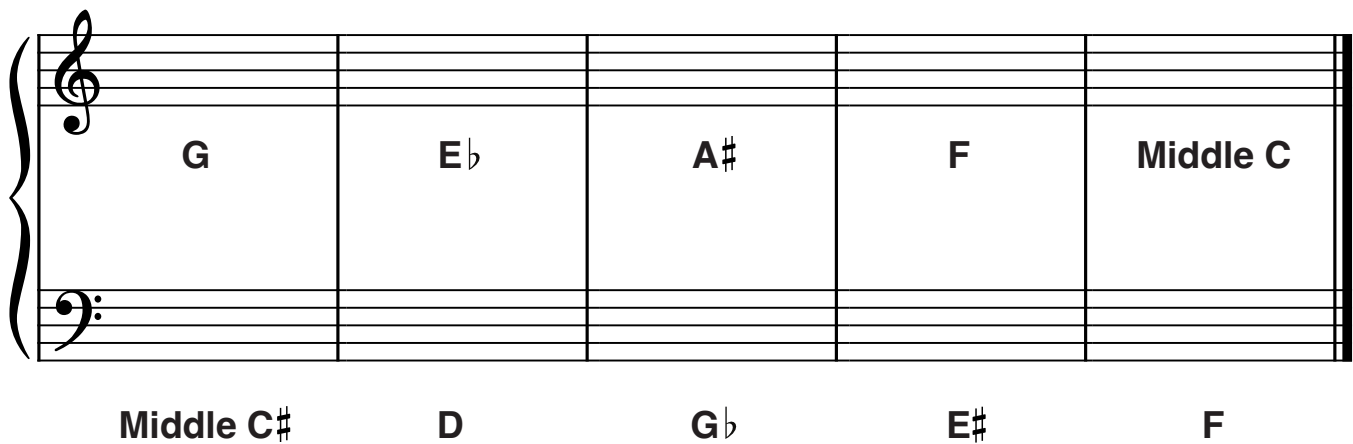
# Theory Level 4 – Note Writing

Draw the notes on the staff. Use whole notes. Remember to correctly place flats and sharps.



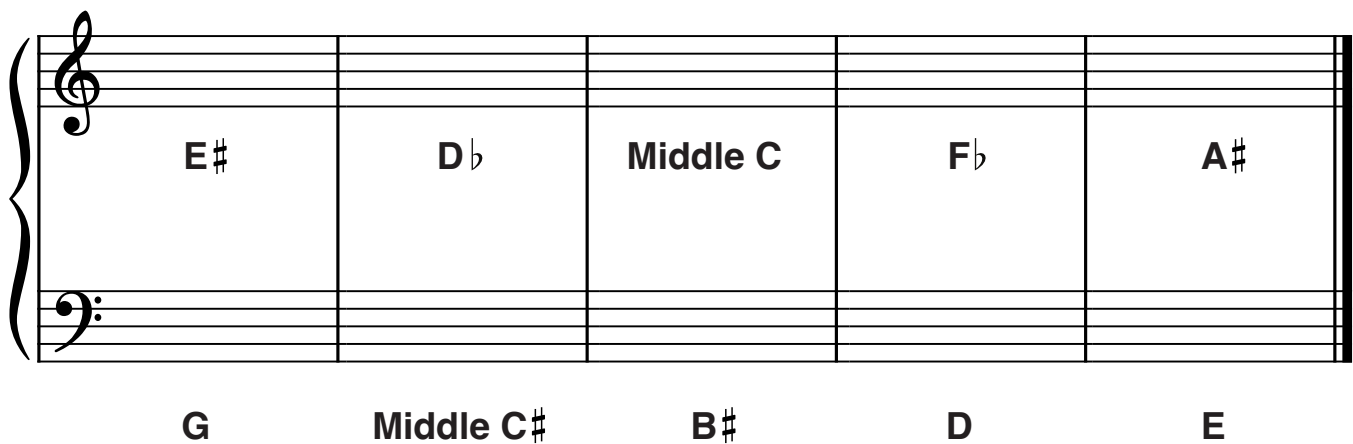
A musical staff with five measures. The top staff has a treble clef and the bottom staff has a bass clef. The notes to be written are:

A	C#	E	G#	B $\flat$
D	F	A $\flat$	C	B#



A musical staff with five measures. The top staff has a treble clef and the bottom staff has a bass clef. The notes to be written are:

G	E $\flat$	A#	F	Middle C
Middle C#	D	G $\flat$	E#	F



A musical staff with five measures. The top staff has a treble clef and the bottom staff has a bass clef. The notes to be written are:

E#	D $\flat$	Middle C	F $\flat$	A#
G	Middle C#	B#	D	E