Theory Level 6 – Scale Identification Set 2

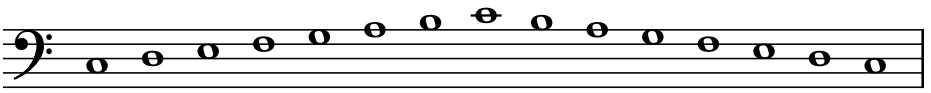

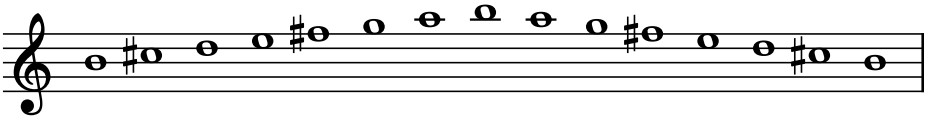

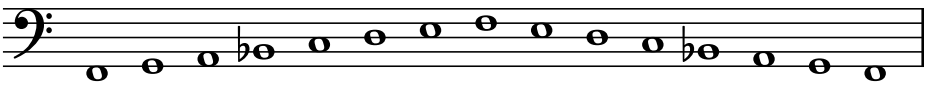

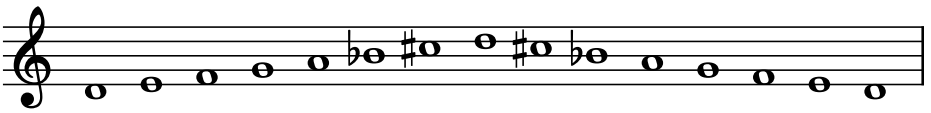

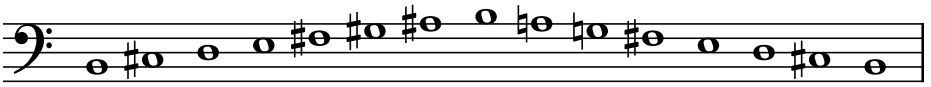

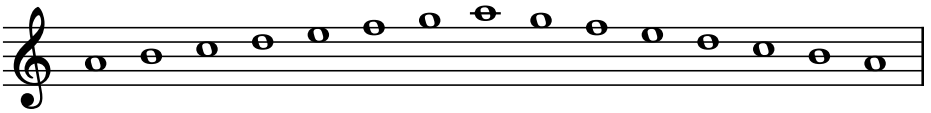

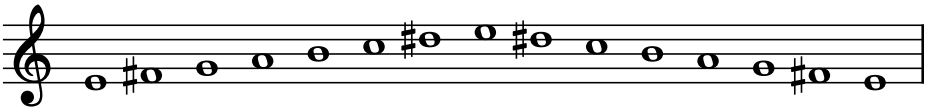

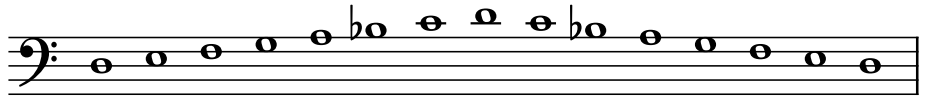

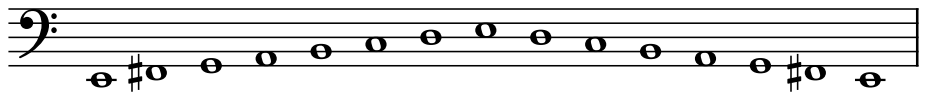

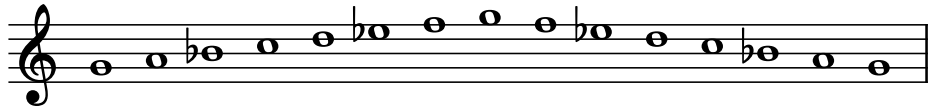

Write the name of each scale. Include Major, natural minor, harmonic minor, or melodic minor in your answer.